Calculating Volume

Name: _____ **Date:** _____

Calculate the volume of each solid.

(1)

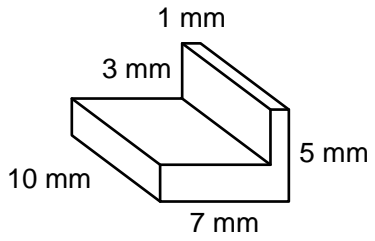

Volume: _____

(2)

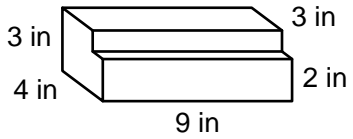

Volume: _____

(3)

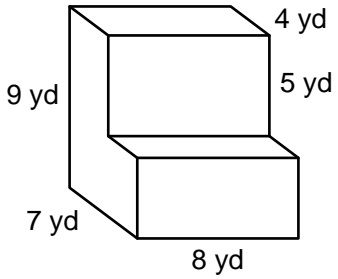

Volume: _____

(4)

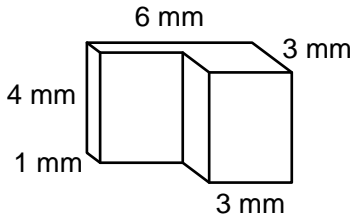

Volume: _____

(5)

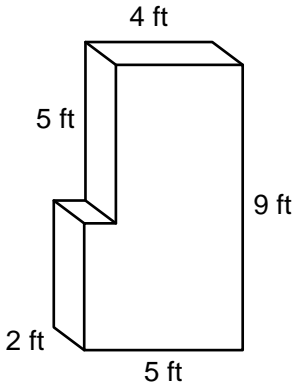

Volume: _____

(6)

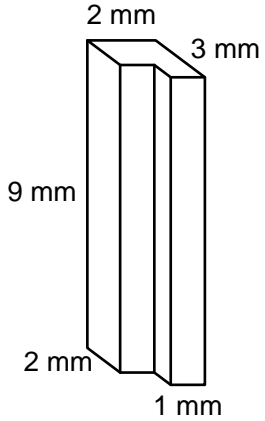

Volume: _____

(7)

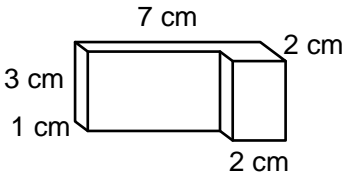

Volume: _____

(8)

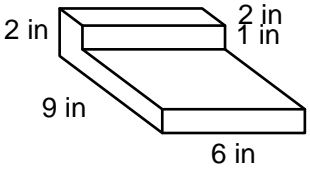

Volume: _____

(9)

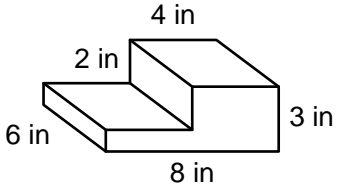

Volume: _____

Copyright ©2017 WorksheetWorks.com